Name _____ Date _____

10.1 Practice A

In Exercises 1 and 2, give the percent of the area under the normal curve represented by the shaded region.

1.

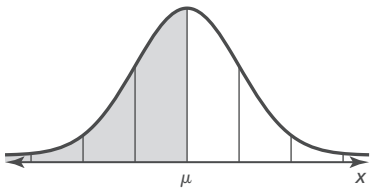

2.

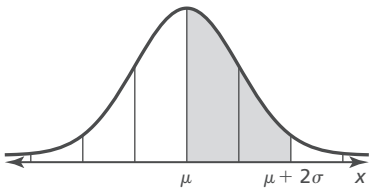

In Exercises 3–5, a normal distribution has mean μ and standard deviation σ. Find the indicated probability for a randomly selected *x*-value from the distribution.

3. $P(x \geq \mu + 3\sigma)$ **4.** $P(x \geq \mu - 3\sigma)$ **5.** $P(\mu - 2\sigma \leq x \leq \mu)$

In Exercises 6–8, a normal distribution has a mean of 28 and a standard deviation of 3. Find the probability that a randomly selected *x*-value from the distribution is in the given interval.

6. between 25 and 31 **7.** between 22 and 28 **8.** at least 31

9. The scores on an entrance mathematics exam are normally distributed with a mean of 76 and a standard deviation of 9.

a. About what percent of students have scores between 67 and 94?

b. About what percent of students have scores above 85?

10.

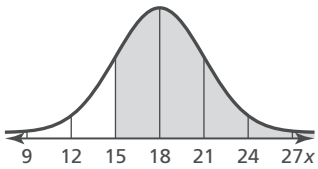

A normal distribution has a mean of 18 and a standard deviation of 3. Describe and correct the error in finding the probability that a randomly selected *x*-value is in the given interval.

The probability that *x* is at least 15 is 0.8385.

Copyright © Big Ideas Learning, LLC
All rights reserved.