Name _____ Date _____

9.3 Practice B

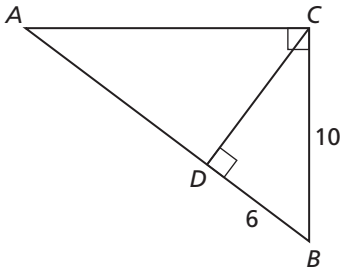

In Exercises 1–3, use the diagram.

1. Identify the similar triangles.
2. Which segment's length is the geometric mean of AB and DB?
3. Find CD, AD, and AC.

In Exercises 4–6, find the value of x.

4.

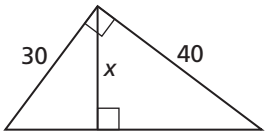

5.

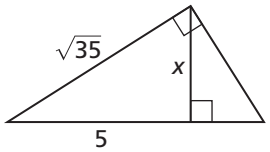

6.

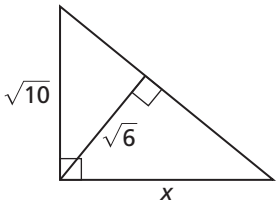

In Exercises 7–9, find the geometric mean of the two numbers.

7. 12 and 24 **8.** 16 and 25 **9.** $\frac{1}{2}$ and 40

In Exercises 10–12, find the value(s) of the variable(s).

10.

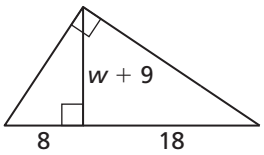

11.

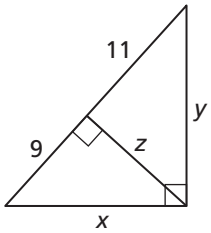

12.

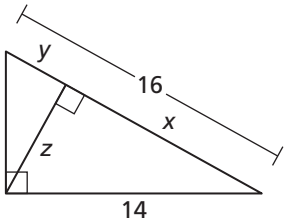

13.

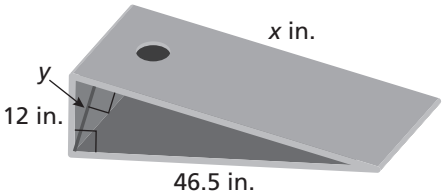

You build a cornhole game. The game is constructed from a sheet of plywood supported by two boards. The two boards form a right angle and their lengths are 12 inches and 46.5 inches.

a. Find the length x of the plywood to the nearest inch.

b. You put in a support that is altitude y to the hypotenuse of the right triangle. What is the length of the support? Round your answer to the nearest tenth.

c. Where does the support attach to the plywood? Explain.

Copyright © Big Ideas Learning, LLC
All rights reserved.